Adda247 GET IT ON Google Play

PART-A

Read the comprehension passage below and choose the right answer from the given options.

The great university of life is full of experiences, but to make full use of those experiences, all of us students, teachers and professors – have to be cautious and on guard.

The most essential requisite is character. If your character is lacking and you leave the precincts of the alma mater without your character fully developed, you will be wasting an opportunity of a lifetime.

You have to realize that India has to attain its rightful place in the comity of nations. The leadership of Asia would be hers if she conducts herself well and if her citizens make their fitting contribution to nation's resurgence. Whatever trials and troubles we might have passed through, there is no denying the fact that we have a precious inheritance and the teachings we have received from the departed leaders are great assets for us.

India abounds in the resources of nature and manpower. They are awaiting full use. That task must devolve on young men and women. We ourselves were trained in the school of experience. We fought for freedom and we have attained that prize for you. It is now up to you to prove yourself worthy of the same. This you can do only if you work with single-minded devotion to the cause of the country. It is only then that you can deserve this freedom and be proud of it.

– Excerpt of speech by Sardar Vallabhbhai Patel

Adda247

1. What did Patel not mean when he said, "You have to realize that India has to attain its rightful place in the comity of nations"? Choose the right answer.
   A. Community of people
   B. Group of nations which wage war against other
   C. Friendly and cordial relationship with other nations
   D. Nations from a continent

2. What does Patel mean when he says, 'India abounds in the resources of nature and manpower'? Choose the right answer.
   A. Indians are a great resource for development
   B. India has a vibrant economy
   C. India's natural resources and population are a great resource
   D. India's lack of manpower

Test Prime

ALL EXAMS, ONE SUBSCRIPTION

70,000+ Mock Tests

Personalised Report Card

Unlimited Re-Attempt

600+ Exam Covered

Previous Year Papers

500% Refund

IBPS

NABARD

INDIAN RAILWAYS

ATTEMPT FREE MOCK NOW

Adda247 GET IT ON Google Play

3. If 2A = 3B = 4C, then A:B:C is :
   A. 2:3:4
   B. 4:3:2
   C. 6:4:3
   D. 20:15:2

4. If 7 spiders make 7 webs in 7 days, then 1 spider will make 1 web in how many days?
   A. 1
   B. 7/2
   C. 7
   D. 49

5. In a day, how many times the minute hand and hour-hand make right angle between them?
   A. 12
   B. 20
   C. 22
   D. 44

6.

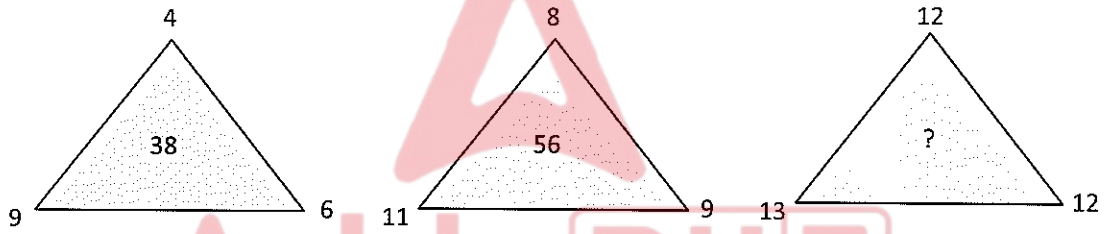

Which of the following alternatives will replace the question mark in the third triangle?
   A. 74
   B. 78
   C. 108
   D. 90

7. The proposal for framing the constitution of India by an elected Constituent Assembly was made by;
   A. Simon Commission
   B. Government of India Act, 1935
   C. Cripps Mission
   D. British Cabinet Delegation

8. In NEP 2020, the current 10+2 system to be replaced by a new curricular structure. What is the new curricular structure?
   A. 3+4+4+5
   B. 5+3+3+4
   C. 4+3+3+5
   D. 5+4+3+3

9. Who among the following dignitaries will be the Chief Guest on the occasion of the 2024 Republic Day of India?
   A. President of France
   B. President of USA
   C. President of Russia
   D. Prime Minister of the UK

10. The antonym of '**Manifested**' is :
   A. Revelation
   B. Promoted
   C. Considered
   D. Concealed

Adda247 GET IT ON Google Play

11. The dog is faithful _____ his master.

A. to
B. with
C. for
D. in

12. There are some deers and hens in a zoo. By counting heads they are 80 and total number of their legs are 200. How many hens are there?

A. 20
B. 40
C. 60
D. 70

13. P, Q, R and S are four consecutive numbers. If the sum of P and S is 103, what is the product of Q and R?

A. 2562
B. 2652
C. 2550
D. 2970

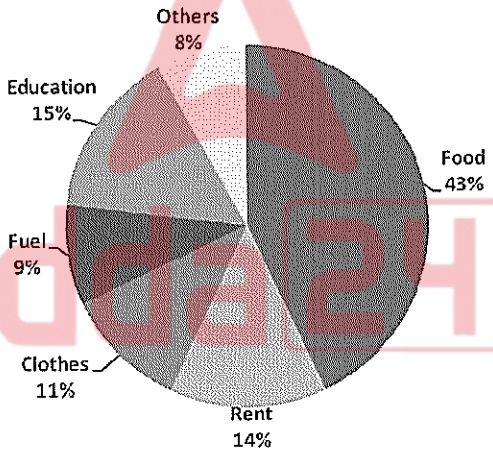

The following Pie Chart shows the expenditure incurred by a family over different heads. Study the Pie Chart carefully and answer the following questions:

14. The total income of the family is Rs. 25000. What is the percentage of expenditure incurred on rent with respect to expenditure on fuel?

A. 64.29%
B. 155.56%
C. 165.56%
D. 62.49%

15. Find the missing number : 78, 155, 309, ?, 1233

A. 617
B. 923
C. 525
D. 865

16. Player : Team : : Ship : ?

A. Port
B. Ocean
C. Fleet
D. Captain

Adda247 GET IT ON Google Play

17. Which of the following Amendments is also known as the 'Mini Constitution' of India?
A. 44th Amendment
B. 42nd Amendment
C. 74th Amendment
D. 7th Amendment

18. The following city secured first position in Swachh Vayu Sarvekshan-2023:
A. Mysuru
B. Bhopal
C. Indore
D. Chennai

19. Which of the following sentence is correct:
A. When have you joined this university?
B. When you do join this University?
C. How long have you been joined this University?
D. How long are you joined this University?

20. Indicate incorrect part in the following sentence: We have received no complain about the inferior quality of the fans.
A. Have received
B. no complain
C. the inferior quality
D. of the fans

21. If height of a triangle is decreased by 40% and its base is increased by 40%, what will be the effect on its area:
A. 8% increase
B. 16% increase
C. 16% decrease
D. no change

22. Select the correct combination of mathematical signs to sequentially replace the * signs and balance the given equation:
A. ÷ - x +
B. ÷ x + -
C. + x - ÷
D. x - ÷ +

23. Choose the correct alternative to complete the series : BMY, DNW, FOU, _____
A. GHO
B. HGO
C. HPS
D. HPT

24. E is the sister of B. A is the father of C. B is the son of C. Then what is the relation of A with E:
A. Grandfather
B. Granddaughter
C. Father
D. Great Grandfather

25. The following Ministry has launched the 'ULLAS (Understanding Lifelong Learning for All in Society) initiative':
A. Ministry of Education
B. Ministry of Finance
C. Ministry of Corporate Affairs
D. Ministry of MSME

Adda247 GET IT ON Google Play

26. Read the fragmented sentence find out whether there is any grammatical error. The error, if any will be in one part of the sentence. (Ignore the errors of punctuation, if any).

A. We discussed about the problem so thoroughly
B. on the eve of the examination
C. that I found it very easy to work it out
D. No error

27. Choose the **correct meaning** of the following proverbs/ idioms. **To keeps one's temper**

A. To become hungry
B. To be in good mood
C. To preserve one's energy
D. None of these

28. A train 125 m long passes a man, running at 5 lm/hr in the same direction in which the train is going, in 10 seconds. The speed of the train is

A. 45 km/hr
B. 50 km/hr
C. 54 km/hr
D. 55 km/hr

29. The sum of ages of 5 children born at the intervals of 3 years each is 50 years. What is the age of the youngest child?

A. 4 years
B. 8 years
C. 10 years
D. None of the above

30. Odometer is to mileage as compass is to

A. speed
B. hiking
C. Needle
D. direction

31. In how many ways can the letters of the word 'LEADER' be arranged?

A. 72
B. 144
C. 360
D. 720

32. Development expenditure of the Central government does not include

A. defense expenditure
B. Expenditure on economic service
C. Expenditure on social and community services
D. grant to states

33. The **Shanti Swarup Bhatnagar Award** is given by which of the following organizations?

A. Council for Scientific and industrial research
B. Indian Council for Agriculture Research
C. Indian National Science Academy
D. ISRO

Adda247 GET IT ON Google Play

34. The ties that bind a family together are so _____ that they can hardly withstand any strain.

A. Tenacious
B. twisted
C. tenous
D. tentative

35. Mark the correct spelling

A. euthansia
B. euthensia
C. euthanasia
D. euthenatia

36. 45% of 750 – 25% of 480 = ?

A. 216
B. 217.50
C. 236.50
D. 245

37. How long does a train 110 meters long running at the speed of 72 km/hr. take to cross a bridge 132 meters in length

A. 9.8 sec
B. 12.1 sec
C. 12.42 sec
D. 14.3 sec

38. In a certain code language, STRAIGHT is written as TSARGITH. How will THURSDAY be written as in that language?

A. UHTDRSYA
B. HTRUDSYA
C. HTRUDSAY
D. AYSDURTH

39. If point E is in 15m north of Point D. Point F is in 20m north of Point C. Point A is in 35m east of Point F. Point P is in 25m south of Point A. Point E is in 20m east of Point P, then, what is the direction of Point F with respect to Point P?

A. North West
B. North East
C. South West
D. South East

40. Which of the following glacier's melting waters are the main source of the Nubra river in the region of Ladakh?

A. Nanda Devi Glacier
B. Siachen Glacier
C. Gangotri Glacier
D. Rongbuk Glacier

Adda247 GET IT ON Google Play

PART – B

41. Programs stored in ROM are called as
A. Fireware
B. Formware
C. Farmware
D. Firmware

42. Where can we find the Ruler option in MS Word File?
A. Format
B. View
C. Edit
D. File

43. How many schedules does the 'RTI Act, 2005' have?
A. 5
B. 10
C. 2
D. 8

44. Which section deals with information exempted from the RTI Act?
A. Section 6
B. Section 9
C. Section 7
D. Section 8

45. Which of the following statements are correct about deemed universities?
(i) The Governor of the State is the chancellor of deemed universities.
(ii) They can design their own syllabus and course work.
(iii) They can frame their own guidelines regarding admission and fees.
(iv) They can grant degrees.

Select the correct answer from the codes given below:
A. (i), (ii) and (iii)
B. (ii), (iii) and (iv)
C. (i), (iii) and (iv)
D. (i), (ii), (iii) and (iv)

46. Who among the following happens to be the *ex-officio* chairperson of the Senate of School of Planning and Architecture (SPA) as per the SPA Act, 2014?
A. Chairperson, Board of Governors
B. Director
C. Dean, Academics
D. Registrar

47. In respect of Pension Fund Managers (PFMs), which financial institutions manage pension contributions of Central Government Employees under New Pension Scheme?
A. HDFC, SBI and LIC
B. SBI, ICICI and HDFC
C. SBI, UTI and LIC
D. KOTAK, SBI and ICICI

Adda247 GET IT ON Google Play

48. PFMS stands for

A. Public Fund Monitoring Scheme
B. Public Financial Management System
C. Parallel Financing Management Scheme
D. Post Filling Monitoring System

49. _____ are attempts by individuals to obtain confidential information from you by falsifying their identity

A. Phishing trips
B. Computer viruses
C. Spyware scams
D. Phishing scams

50. The Central Information Commission falls under which ministry?

A. Ministry of Home Affairs
B. Ministry of Personnel
C. Ministry of Human Resource Development
D. None of the above

51. What is record management process

A. Identifying records
B. Classifying records
C. Storing records and coordinating internal and external access
D. All of the above

52. How is the information in a data source organized?

A. Chart
B. Matrix
C. Table
D. Paragraphs

53. Which article of the constitution deals with removal/ dismissal of a Civil Servant?

A. Article 25
B. Article 256
C. Article 311
D. Article 377

54. The purpose of value education is best served by focusing on

A. Cultural practices prevailing in the society
B. Norms of conduct laid down by a social group
C. Concern for human values
D. Religious and moral practices and instructions

55. Based on which committee recommendations the Indian Government has announced the new National Education Policy (NEP) 2020.

A. Dr. T S Subramanian committee
B. Dr. Mudaliyar committee
C. Dr. Radhakrishnan committee
D. Dr. K Kasturirangan

Adda247 GET IT ON Google Play

56. Shortcut key to insert hyperlink in MS Word is?

A. Ctrl + K
B. Ctrl + H
C. Alt + K
D. Alt + H

57. Which of these is a non-profit domain?

A .com B. .org C. .in D. None of these

58. In which of the following years, the Parliament enacted the Official Language Act?

A 1963 B. 1964 C. 1957 D. 1955

59. The benefit under Modified Assured Career Progression Scheme is available up to Pay Level _____?

A 17 B. 15 C. 14 D. 13

60. Dependency criteria in respect of 'Dependent Family Members' does not apply on _____?

A son B. daughter C. parents D. spouse

61. Which among the following does not come under minor penalty as defined in CCS (CCA) Rules, 1965?

A. Withholding of promotion
B. Recovery from Pay
C. Warning
D. Censure

62. Which Rule provision of the CCS (CCA) Rules is to be considered by the Appellate Authority in case of appeal against the order of suspension?

A. Rule 10
B. Rule 11
C. Rule 12
D. None of these

63. 'Deemed Refusal' under the RTI Act, is _____

A. A failure to provide information by PIO within stipulated time
B. An FAA's refusal to hear a first appeal within 30 days
C. An applicant's refusal to pay fee
D. An APIO's refusal to provide information on request by an applicant

64. Which of the following is not a function of personal staff of Officer?

A. Maintaining engagement diary
B. Managing tours
C. Being aware of key performance areas
D. Distribution of work among staff, training and helping them

Adda247 GET IT ON Google Play

65. What is expansion of CRU?

A. Central Record Unit
B. Central Registration Unit
C. Central Registry Unit
D. Custodian of Records of the Union

66. What is transition mode?

A. Processing of receipts and file done electronically
B. Receipts are done electronically
C. Processing of receipts of files done physically and tracking is done electronically
D. Tracking of files electronically processed

67. What does the term 'PUC' used for flagging a paper in a file, stands for?

A. Paper Under Correspondence
B. Paper Under Current file
C. Paper Under Consideration
D. Placed Under Compliance

68. What are the two file numbering systems in use in the secretariats?

A. Common and E file number systems
B. Functional and subject classified file number system
C. Conventional and modern file number system
D. Primary and Secondary file number system

69. How should the notes portion and correspondence portion of a file be numbered?

A. Only correspondence portion is to be numbered
B. Only notes portion is to be numbered
C. The notes portion and correspondence portion are to be numbered sequentially
D. The notes portion and correspondence portion are to be numbered separately

70. Which one of the following statements is true relating to the purpose of reminder diary?

A. To remind further action in any file on a specified future date
B. To remind the activities to be completed in a day
C. To note down court cases to be dealt with in a seat
D. To note down pending meetings related to the section

71. In shorthand, consonant 'K' is written at the following angle horizontally with light impression:

A. 0 ∘
B. 30 ∘
C. 60 ∘
D. 90 ∘

72. In shorthand, if the first sounded vowel in a word is of second place, where will the first consonant of that word be written:

A. Above the line
B. Below the line
C. Through the line
D. On the line

Adda247 GET IT ON Google Play

73. In shorthand, if a vowel comes after a Diphthong, a small tick is attached to that Diphthong in the:
A. Same direction
B. Opposition direction
C. Bottom
D. Top

74. In shorthand, when attached to a straight stroke with an initial attachment (circle, loop or hook), the Shun hook is written on the side _____ to the initial attachment:
A. Opposite
B. Parallel
C. Perpendicular
D. External

75. In MS Excel, to drag a selected range of data to another worksheet in the same workbook, one should use the:
A. Tab Key
B. Alt Key
C. Shift Key
D. Ctrl Key

76. What does IP stand for:
A. Internet Process
B. Instant Processing
C. Internet Protocol
D. Information Program

77. Duties of a Section Officer in a Department do not include:
A. Making entries in the receipt/ dispatch register
B. Training, helping and advising the staff
C. Management and coordination of work
D. Maintenance of order and discipline in the section

78. Cases, on which the Section Officer records the reason, in brief, why no action is necessary and files such cases at the dak stage itself are known as:
A. Ephemeral Cases
B. Routine Cases
C. Repetitive Cases
D. Planning and Policy cases

79. The process of identifying a document, decision and facts mentioned in a note, draft or office copy of the communication issued is called:
A. Drafting
B. Referencing
C. Indexing
D. Docketing

80. The following is not a 'Service Matter':
A. Disciplinary Matters
B. Eviction Proceedings under Public Premises Act
C. Teaching underprivileged children under Rashtriya Uchhatar Shiksha Abhiyan
D. Determination of marital status for purpose of family pension

*****

Adda247 GET IT ON Google Play

SCHOOL OF PLANNING AND ARCHITECUTRE, BHOPAL

Written Test for the post of Personal Assistant

Date of Examination: 24/01/2024

ANSWER SHEET

ROLL NUMBER OF THE CANDIDATE:_____

Q.				
1		B		
2			C	
3			C	
4			C	
5				D
6		B		
7			C	
8		B		
9	A			
10				D
11	A			
12			C	
13		B		
14		B		
15	A			
16			C	
17		B		
18			C	
19	A			
20		B		

Q.				
21			C	
22	A	B	C	D
23			C	
24	A			
25	A			
26	A			
27		B		
28		B		
29	A			
30				D
31			C	
32	A			
33	A			
34			C	
35			C	
36		B		
37		B		
38		B		
39	A			
40		B		

Q.				
41				D
42		B		
43			C	
44				D
45		B		
46		B		
47			C	
48		B		
49				D
50		B		
51				D
52			C	
53			C	
54			C	
55				D
56	A			
57		B		
58	A			
59		B		
60				D

Q.				
61			C	
62	A			
63	A			
64				D
65		B		
66			C	
67			C	
68		B		
69				D
70	A			
71	A			
72				D
73		B		
74	A			
75				D
76			C	
77	A			
78	A			
79		B		
80			C	

Total questions attempted by the Candidate: _____

Number of answers marked more than one option: _____

I hereby declare that the information given above is correct.

Signature of the Candidate _____ Signature of the Invigilator _____

Note: All candidates were awarded marks for Question No. 22 of the question paper.